D.A.V. Police Public School

(Under the direct control of D.A.V. College Managing Committee, New Delhi)
Affiliated to CBSE New Delhi: 532059 (to be upgraded up to Senior Secondary)
Police Lines, Narnaul-123001(Haryana)
E-mail: davppsnnl@gmail.com, Website: www.davppsnnl.in
Contact No. 01282-254253,254255, 9811459135

Let's welcome 2023 together with a new hope and New aspirations...

Dear parents

As it's the time to say good bye to the year 2022 and welcome 2023 , let's begin our journey together to brighten the lives of little ones - our students with the spark of knowledge and happiness.
The year 2022 was full of colours of celebrations as the School got affiliation from CBSE upo Secondary Classes. In the next session i.e 2023 , the first batch of class 10 will be getting ready to bring laurels to us . I assure you that we will leave no stone unturned to impart quality education and improve the performance of all . It's a matter of great joy to share with you the achievements of our students in the year 2022 .
Let's have a look at the achievements :

NATIONAL LEVEL

- **Navya Sangwan** - Class IV was awarded with Silver Medal for participation in All India NTSEE Exam 2021-22 National Level.
- **Tarush** – Class II was awarded with Silver Medal for participation in All India Silver Zone Exam 2021-22 National Level.
- **Nishant** of class IV grabbed Gold Medal & **Mayank Yadav** of Class V grabbed Bronze Medal in 4th Haryana (Qwan Ki Do (M&W) Championship 2022-23 organized at Talkatora stadium New Delhi on 27 Nov to 29 Nov 2022.

STATE LEVEL

- **Devansh** – Class VI grabbed 2nd position in Painting Competition organized by Central University of Haryana, Mahendergarh held on 28 Feb .2022 on the occasion of National Science Day.
- **Mayank Yadav** of class V grabbed Gold Medal, **Ganesh** of class IX grabbed Silver Medal & **Nishant** of class IV Grabbed Bronze Medal in 4th Haryana (Qwan Ki Do (M&W) Championship 2022-23 organized by Maharshi Dayanand University Rohtak.
- **Mansvi – Class VI won 41ST North Zone Shooting Championship in Air Pistol 10m.**
  - Good Luck to Mansvi for National Shooting Championship

ACHIEVEMENTS IN D.A.V. SPORTS 2022-23

STATE LEVEL

- Held at Ambala from 13 to 15 Nov 2022 Students of D.A.V Police Public School, Narnaul won accolades by securing the following position:
  1. Lakshay Silver Medal in Wushu 2. Deepanshi Silver Medal in Wushu
- **Good Luck to Lakshay for D.A.V. National Sports**

DISTRICT LEVEL

- Our school performed brilliantly and bagged 8 Gold medals and 3 silver medals in S. G .F. I District, Taekwondo Championship held at SD Sr. Sec School, Kanina.
  - **Gold Medal –** Deepanshu, Mahi, Isha, Ganesh, Bhumika, Vansh, Aman, Nitesh
  - **Sliver Medal -** Kartik , Deepti, Lkshay
- The School Proudly hosted Cub & Bulbul Rally at District Level at 15 September to 17 September 2022

ACHIEVEMENTS IN D.A.V. SPORTS 2022-23

- **CLUSTER LEVEL :-** Students of D.A.V Police Public School, Narnaul won accolades by securing the following at D.A.V. National sports

  Gold medal - Lakshay, Hemant, Deepanshi, Chirag , Ganesh

  Sliver Medal – Aman, Deepanshu, Mahi,

FUTURE NATIONAL LEVEL PLAYERS

- Manasvi Lakshay Nishant

I on behalf of the management, staff and students wish you all a very happy and prosperous New year.
May the new year fill your life with lots of happiness, good health and prosperity. May the New year add spark of knowledge and good experience in the lives of our children. May our children be happier , healthier and wiser.
May this new year give us many more reasons to smiles. May the new year fill the whole World with peace and happiness.

With Best Wishes & Regards
Manju Malhotra
Principal

Please note down the General Information :

School Timings in winter :

- The school timings are 8.50 a.m. to 2.50 p.m. for students of Classes 1 to 9 .
- Students of classes Nursery to UKG are allowed to leave school after 1.50p.m. on parents request .

PTM

- Please note that there will be half day for students on Every 2 Saturday and 4 Saturday. PTM will be on every 2 Saturday of the month. from 12.30 p.m. to 1.30 p.m.
- Special PTM will also be called before exams or on result declaration other than 2 Saturday on prior information.

Winter uniform

- Students of classes Nursery to 2 wear track suit with black shoes on all working days except Wednesday and Saturday. On Wednesday and Saturday, they wear activity uniform with white shoes.
- Students of classes 3 onwards wear the same uniform as in summer with school jersey and blazer with black shoes . School belt and socks are same as in summer.
- For any further clarification regarding the Uniform for Girls and Boys from classes 3 onwards please contact class teachers.
- On Saturday, House uniform with white shoes are worn . House uniform is same for boys and girls.

Regarding Tuition Fee

Parents are requested to deposit fee bi-monthly.

The school has considered parents problems to deposit fee bi-monthly in the year 2022 due to financial issues after covid. But from the year 2023 i.e. from January it will be mandatory for all to deposit the fee bi-monthly. Please contact fee office for assistance and more clarity .

Parents are also requested to deposit fee/ pending dues if any to avoid late fee fine .

Visiting Hours with Principal

Parents can visit the office for any complaint, feedback or suggestions after school timings on all days (preferable Tuesday and Thursday.)

Hope all these information will help you to coordinate with the school in a better way .

Please note down the important points :

- Winter Break -Saturday 31 December 2022 to Saturday 7 January 2023. School will reopen on Monday i.e. on 9 January 2023.
- Holidays in January 2023 -14 January - Makar Sankranti, 26 January - Republic Day
- PT-4 will start from 16 January 2023, Please note down Date-Sheet & Syllabus –

DATE	I	II	III	IV	V
16-01-23 Monday	Eng.	Eng.	Maths	G. Sc.	Hindi
17-01-23 Tuesday	Hindi	Hindi	S. Sc.	Maths	Eng
18-01-23 Wednesday	Maths	Math	Hindi	Eng.	Maths
19-01-23 Thursday	E.V.S	E.VS	Eng	Hindi	G. Sc.
20-01-23 Friday			G. Sc.	S. Sc.	Skt.
21-01-23 Saturday					S. Sc.

हिंदी – पुस्तक भाषा अभ्यास ,भाषा माधुरी - पाठ - 13 चतुर चित्रकार पाठ -14 एक थी स्वाति |अनुच्छेद - खेलों का महत्व	
Maths- Unit – 10 Angle Unit – 11 Perimeter Unit – 12 Area	Science- Chapter-8 (Water Scarcity and Conservation of Water)Chapter-9 (Safe Handling and Storage of Water)
Social Science- L-10-TravelsAnd Tours L-11- Let us Travel	English- English Reader- 1. Fantasy (poem) 2. In the Land of Lilliput 3. Clever Fox (story) Eng. Practice-1. Verbs2.Adverbs

- Dear students, you should enjoy the vacation and also develop positive skills. Also try to make the following habits:-
  1. Maintain your routine with yoga & meditation.
  2. Develop reading skills as it helps for healthy mind.
  3. Take Healthy diet.

CIASS- IV **ASSIGNMENT-5 (2022-23)**

Subject - Hindi

प्रश्न -1 नीचे दिए गए शब्दों के लिए विशेषता या विशेष बात बताने वाले शब्द चुनकर लिखिए -

क. ..... पहाड़ ख. ..... पत्ते ग ..... पेड़ घ. ..... शेर ड़. .....चित्रकार

प्रश्न -2 दिए गए अनेक शब्दों के लिए एक शब्द चुनकर लिखिए -

क. जो चित्र बनाए.....
ख. जो कविता लिखें.....
ग. जो वन में रहे.....
घ. जो काम से जी चुराए....

प्रश्न - 3 नीचे दिए गए शब्दों के लिंग बदलकर लिखिए-

क. माता..... ख. मामा.....
ग. मालिक..... घ. श्रीमान.....

प्रश्न -4 नीचे दिए गए शब्दों के विलोम शब्द लिखिए -

क. विष ख. साहस ग. अंधकार घ. हानि

प्रश्न -5 दिए गए शब्दों के समान अर्थ वाले शब्द चुनकर लिखिए –

क. कायर ख. पहाड़ ग.चित्र घ. आँख

प्रश्न -6 नीचे दिए गए मुहावरों के अर्थ लिखिए

क. नौ दो ग्यारह होना ख. हाथों के तोते उड़ना ग. अंगूठा दिखाना

प्रश्न -7 नीचे पूछे गए प्रश्नों के उत्तर दीजिए-

प्रश्न -1 चित्रकार कहाँ परचित्र बना रहा था**?**
प्रश्न -2 चित्रकार के सामने कौन आ गया**?**
प्रश्न -3 झील के किनारे क्या था**?**
प्रश्न -4 चित्रकार ने नाव पकड़कर क्या किया**?**
प्रश्न -5 स्वाति का शहर के स्कूल में दाखिला क्यों करवाया गया था**?**
प्रश्न -6 विषैली गैस का चोरों पर क्या असर हुआ**?**
प्रश्न -7 स्वाति को पुरस्कार क्यों दिया गया**?**

प्रश्न -8 "खेलों के महत्व " पर अनुच्छेद लिखिए |

Subject - English

Q1. Read the poem carefully and answer the following questions.

The rain is raining all around,
It falls on fields and trees sound,
it rains on the terrace and windows pit pat,
In rivers and ponds the croaking frogs sat,
The messengers of rain goggle-eyed frogs are
It falls on the land and sea at par,
It makes many sounds all around,
Even if you have umbrellas above so round.

a) Where is the rain raining?
b) Where does it fall?
c) Where does rain make pit pat sound?
d) Where are the frogs sitting?
e) Who are the messangers of rain?

Section-B (Writing)

Q2.Had you been in Gulliver's place, how would you have reacted?

Q3.Imagine you are emperor. Write a letter to Lemuel Gulliver who is about to leave for his country.Because the time has come for him to return to his country after an eventful stay at Lilliput.

Q4.Fill in the blanks with appropriate verbs.

a) Traffic jams ___ a common sight these days.
b) A little mouse ___running upon the lion.
c) My mother ___knocking at the door.

Q5.Fill in the blanks with appropriate adverbs given below. (angrily,tenderly, lovingly, happily)

a) The nurse held the baby_____.
b) The man shouted ____.
c) The mother kissed her child____.

Section-C (Literature)

Q6.How did Gulliver plan to pay back the emperor for his kindness?
Q7.Why did the Lilliputians tie up Gulliver?
Q8.What are your fantasies and dreams?

Subject-Maths

1. **MCQ:**
   i) Sum of four angles of a rectangle is equal to _____ degrees.
   a) 180° b) 360° c) 270° d) 90°
   ii) The best unit to measure area is-
   a) rectangle b) square c) triangle d) circle
2. **T/F:**
   i) Area of a Rectangle = Length x Length
   ii) Angle less than 90° is called acute angle.
3. **Match the following:**

i)

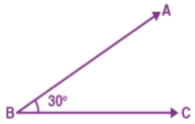

Obtuse Angle

ii)

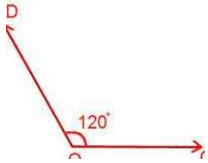

Acute Angle

4. **Fill in the blanks:**
   i) An Angle has _____ Vertex and _____ arms.
   ii) Area of Square = _____x _____
5. **Very Short Answer type Questions:**
   i) Find Area of Rectangle whose length= 8 cm and Breadth= 3 cm
   ii) Draw an angle 30°, also write type of angle.
6. **Short Answer Type Questions:**

i)

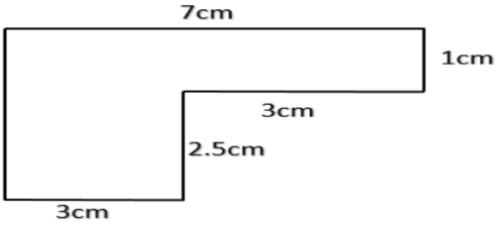

ii)

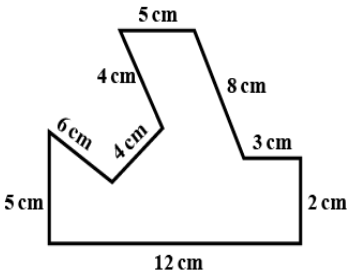

Find the area of the given figure in terms of unit area (Squares)

7. **Long Answer type Questions:**

i)

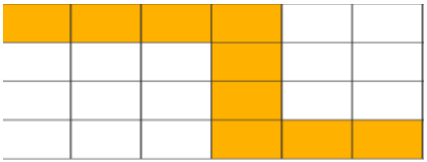

Look at the Letter and Complete the Table.

	letter	Number of Acute angles	Number of Obtuse Angle	Number of right angle
i	**E**			
ii	**X**			

Subject – Science

A. Fill in the blanks.

1. The earth is known as a _____ planet.
2. Setting-up of factories cause a _____ in the level of underground water
3. Cutting of trees in the forests causes a _____in rainfall.
4. Water, which is fit for drinking, is called_____.
5. _____removes dust from water.
6. Water should always be stored in _____ and _____utensils.

B. Write True or False for the following statements.

1. We should not always store drinking water in covered clean containers.
2. We can not allow water to stagnate around our house.
3. We should not use a ladle to take out water from a container.
4. Big factories do not need large amount of water.
5. We can avoid wastage of water by using water after rinsing vegetables for watering plants.

C. Tick (✔) the correct option:

1. Two major natural sources of water are
(a) rain and wells (b) snow and rivers (c) ground water and rivers (d) rain and snow
2. Planting of more trees will help in
(a) reducing the ground water level (b) setting-up more factories
(c) deforestation (d) increasing the rainfall
3. We can avoid wastage of water by
(a) using water sprinkler for irrigation (b) over-irrigation of fields
(c) washing our car with a jet of water (d) allowing water to leak from taps
4. Germs, present in water, may be killed by
(a) simple filtration (b) storing it in covered containers
(c) storing it for many days (d) chlorination
5. By drinking unclean water, one may get a disease like
(a) malaria (b) dengue (c) chikungunya (d) jaundice
6. Dust and other suspended particles present in unclean water can be removed by
(a) boiling (b) keeping it in a fridge (c) filtration (d) chlorination

D. Answer the following questions in brief.

1. State the meaning of the term 'potable water'.
2. Name the diseases which are spread by mosquitoes.
3. State two reasons that are leading to clearing of forests.
4. State one utility of dams.

E. Answer the following questions.

1. State two factors that are responsible for water scarcity and any two ways of conserving water at home.
2. How should the fields be irrigated to reduce wastage of water?
3. Why should water be purified before drinking? What is chlorination?
4. Why is the traditional method of filtration not completely sufficient for making water fit for drinking?
5. Why should we not allow water to stagnate around our houses? Also state two ways that can be used to prevent breeding of mosquitoes in room coolers.

Subject - Social Science

Q1. Tick (✔) the correct option:

A. _____is also known as Plastic money.
a) Cash b) Credit card c) Cheque

B. Niligiri Reserve is present in _____ of India.
a) North b) South c) East

C. _____ tourism includes exploration of remote areas and adventurous activities.
a) Wild life b) adventure c) Pilgrimage.

D. Which steps will help to improve tourism in India?
a) Better transport facility b) banning disfigurement of monuments c) both

E. Which is economical and ideal for transporting heavy goods?
a) Airways b) Railways c) Bullock cart

F. In the hills goods are transported with the help of
a) Bullock cart b) Mule c) Railways

Q2. Fill in the blanks:

[Ana Mudai, loads, travelling, mule, trekking, Farming]

A. People use different means of transport for _____.

B. Railways are ideal for transporting heavy goods and are _____.

C. _____ is the main occupation in the rural areas.

D. On the hilly areas, _____ are used for transporting goods along with coolies.

E. _____ is popular in places like Ladakh, Sikkim or Himalayas.

F. _____ is the highest peak of south India.

Q3. Answer the following questions:

A. How does a 'travel-package' make journey stress free?

B. Which type of tourism do you like the most? Give two reason in support of your answer.

C. How does airways score over railways and roadways.

D. Mention five items that are transported from cities to village and from villages to cities.

Q4. Write the place where you would like to visit and then write down the mode of transport that will be used to reach the place.

Q5. Map Skill

On a political map of India, mark and colour the states where the following cities are located :

- Kerala
- Assam
- Sikkim
- Himachal Pradesh